Niveau : sixieme

Les volumes

Exercice 12 : déterminer le volume de chaque solide

Détermine le volume de chaque solide en prenant pour unité le petit cube.

1 unité de volume (u.v.)

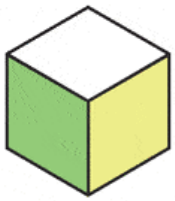

a.

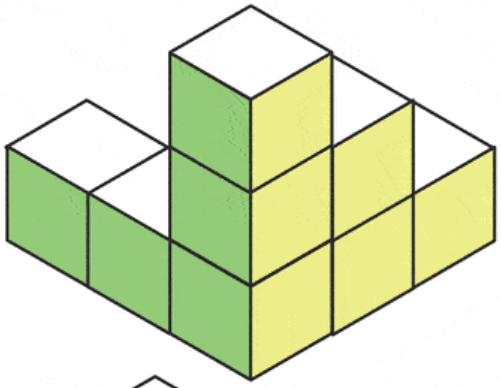

b.

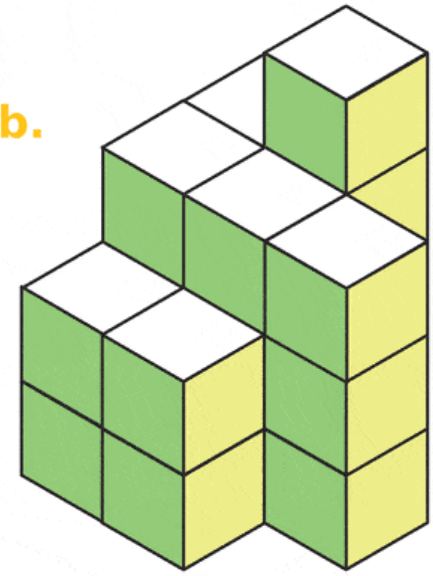

c.

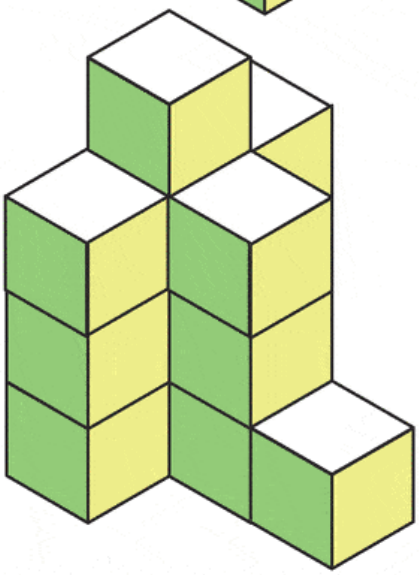

Solide	a.	b.	c.
Volume en u.v.			