Niveau : cinquieme

La proportionnalité

Exercice 41 : compléter ces tableaux de proportionnalité

Remplis ces tableaux de proportionnalité.

× ...

1	12	8	
		24	75

× ...

185		361	
	72	1 444	1 700

× 5

			60
3	10	26	

Document pédagogique téléchargé sur maths-pdf.fr